JustMaths

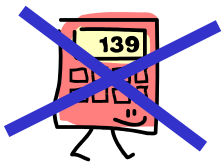

Simplify $4x + 9y - 6x + 5y$

420×52

Draw a stem and leaf diagram to show the below information.

36	54	38	45	41	46	48	51
57	56	37	42	51	47	41	39

Expand $8(2x - 3)$

Share £90 in the ratio of 1:2

Factorise $6x + 12xy$

Express 72 as a product of prime factors

Expand $(x - 2)(x + 4)$

What is x?

Give reasons for your answer

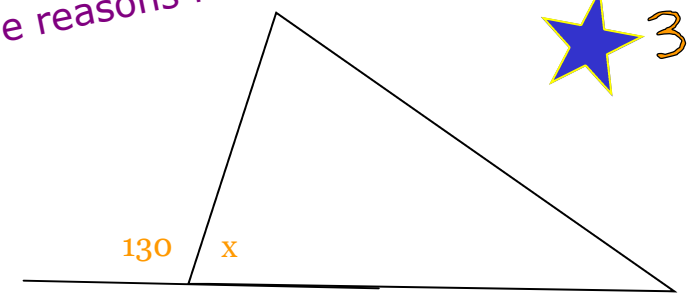

3.21×52

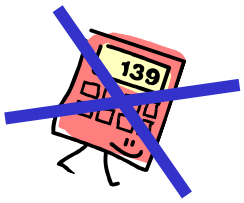

Courtesy of the Northern United Learning Academies

JustMaths

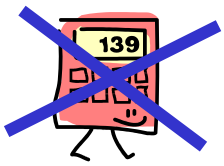

Simplify $4x + 9y - 6x + 5y$

420×52

Draw a stem and leaf diagram to show the below information.

36	54	38	45	41	46	48	51
57	56	37	42	51	47	41	39

Expand $8(2x - 3)$

Share £90 in the ratio of 1:2

Factorise $6x + 12xy$

Express 72 as a product of prime factors

Expand $(x - 2)(x + 4)$

What is x?

Give reasons for your answer

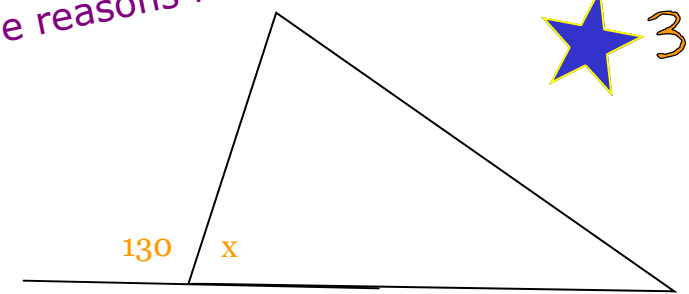

3.21×52

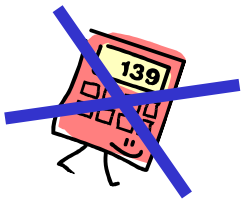

Courtesy of the Northern United Learning Academies