JustMaths

Estimate 8.7×46

Solve $2x + 5 = 37$

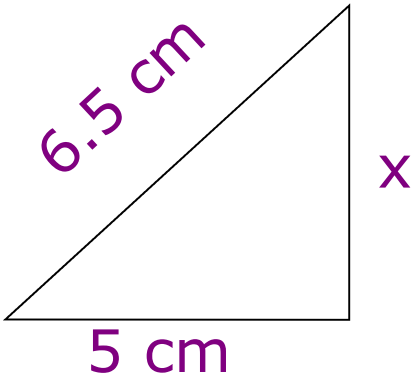

Calculate x

20% of £75

$\frac{2}{3} + \frac{2}{9}$

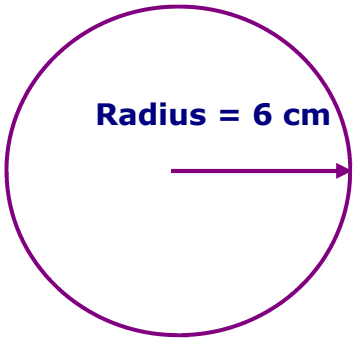

Work out the area

Simplify $m^6 \div m^5$

£1 = $1.25

Convert £280 to $

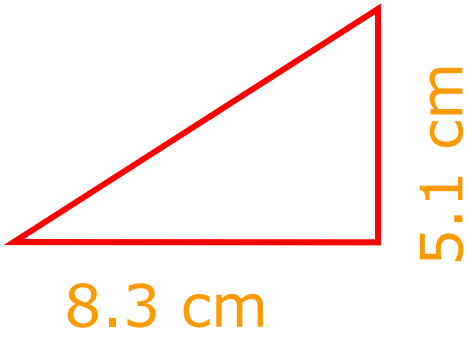

What is the area?

Calculate

$$\frac{1}{1.6 + 2.55}$$

Courtesy of the Northern United Learning Academies

JustMaths

Estimate 8.7×46

Solve $2x + 5 = 37$

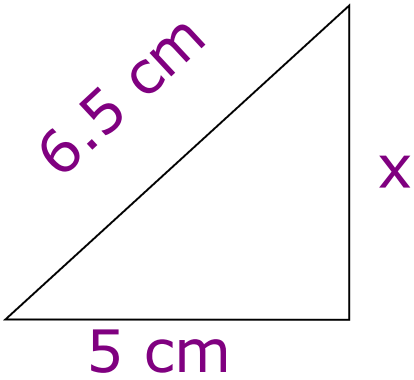

Calculate x

20% of £75

$\frac{2}{3} + \frac{2}{9}$

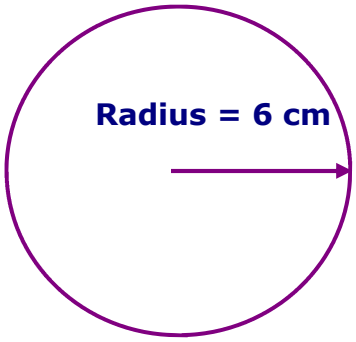

Work out the area

Simplify $m^6 \div m^5$

£1 = $1.25

Convert £280 to $

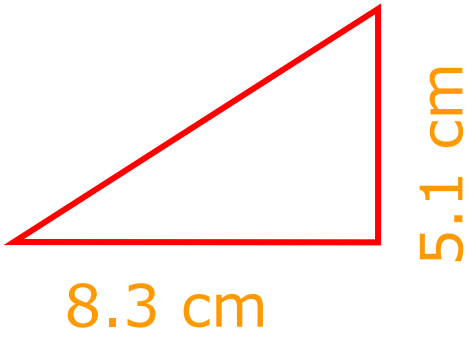

What is the area?

Calculate

$$\frac{1}{1.6 + 2.55}$$

Courtesy of the Northern United Learning Academies