JustMaths

WRITE 0.1 AS A FRACTION

89 x 3

3.9 - 2.7

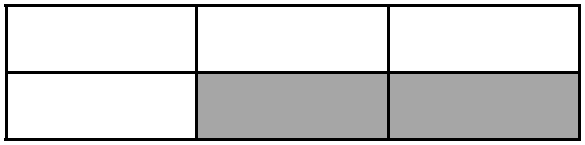

What fraction is shaded?

WHICH OF THE FOLLOWING ARE PRIME NUMBERS?

21, 22, 27, 29

75 - 19

Write 16 as a fraction of 25

4)92

LIST THE FIRST 5 MULTIPLES OF 3

WORK OUT: 410 ÷ 10

© JustMaths 2014

JustMaths

WRITE 0.1 AS A FRACTION

89 x 3

3.9 - 2.7

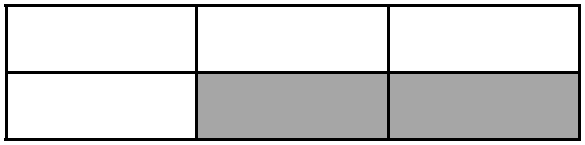

What fraction is shaded?

WHICH OF THE FOLLOWING ARE PRIME NUMBERS?

21, 22, 27, 29

75 - 19

Write 16 as a fraction of 25

4)92

LIST THE FIRST 5 MULTIPLES OF 3

WORK OUT: 410 ÷ 10

© JustMaths 2014