# Decimals – including money (F)

A collection of 9-1 Maths GCSE Sample and Specimen questions from AQA, OCR, Pearson-Edexcel and WJEC Eduqas.

| Name: | |
|---|---|
| Total Marks: | |

1. (a) How many 20p coins would you need to make up £7000?

(a) ..... [2]

(b) Each 20p coin weighs 5 g.

Lizzie says

*I can lift £7000 worth of 20p coins.*

Is Lizzie's claim reasonable?

Show your working and state any assumptions you have made.

[4]

(c) How have any assumptions you have made affected your answer to part (b)?

[1]

2. Emma has done some calculations. Explain how you know the answer is wrong without working out the correct answer.

$0.38 \times 0.26 = 0.827$

[1]

3. Write down a number between 1.56 and 1.57.

..... [1]

4. Eddie and Caroline are going to the school play.

Eddie buys 6 adult tickets and 2 child tickets. He pays £39.

Caroline buys 5 adult tickets and 3 child tickets. She pays £36.50.

Work out the cost of an adult ticket and the cost of a child ticket.

Adult ticket £ .....

Child ticket £ ..... [5]

5. Milly has a 12m length of material.

She uses four lengths of 2.3m to make curtains.

She uses the rest to make cushions.

A cushion needs a length of 0.48m of the material.

Show that she can make no more than five cushions.

[5]

6. (a) Jacob earns £93.20 for 8 hours' work.

He gets the same amount of pay for each hour.

What is his rate of pay per hour?

(a) £ ..... [2]

(b) Lena works for 34 hours from Monday to Friday at her normal rate of pay.

On Saturdays she gets an overtime rate of pay.

The overtime rate is 1.5 times her normal rate.

She works for 4 hours on a Saturday.

Altogether Lena earns £320 for her week's work.

What is her normal rate of pay per hour?

(b) £ ..... [3]

7. Here are some numbers.

9.6 12.6 15.4 7.6 12.4 17.4

Write the numbers in pairs so that the sum of the numbers in each pair is the same.

_____ and _____

_____ and _____

_____ and _____

_____ and _____

[2]

8. Ranjit has six coins in his pocket.

If he picks five of the coins

the most he could pick is £4.60

the least he could pick is £2.70

How much money does he have altogether?

[4]

9.

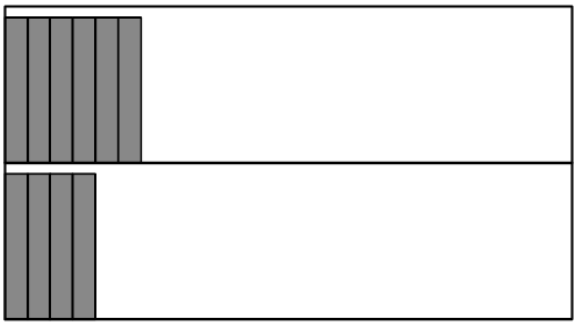

Textbooks are stored on two shelves.

Each shelf is 0.72 metres long.

Each textbook is 30 millimetres wide.

Not drawn accurately

Can 50 textbooks be stored on these shelves?

You must show your working.

[3]

10. All tickets for a concert are the same price.

Amy and Dan pay £63 altogether for some tickets.

Amy pays £24.50 for 7 tickets.

How many tickets does Dan buy?

[4]

11. Work out 2.4 × 0.002

[1]

12. Write the following numbers in order of size.

Start with the smallest number.

0.61 0.1 0.16 0.106

[1]

13. Work out 6.34 × 5.2

..... [2]

14. Martin has 8 pints of soup in a pan.

He also has 24 soup bowls.

He puts 0.3 pints of soup into each bowl.

How much soup has Martin left over?

.....pints [3]

15. Faiza buys

one magazine costing £2.30

one paper costing 92p

two identical bars of chocolate

Faiza pays with a £5 note.

She gets 40p change.

Work out the cost of one bar of chocolate

..... [3]

16. Tracy buys

2 coffees at £1.10 each

3 teas at 95p each

5 sandwiches at £2.15 each

Tracy shares the total cost equally between 5 people.

How much does each person pay?

£ ..... [4]

17. Ibrar buys 3kg of apples.

He also buys 0.4kg of mushrooms.

The total cost is £6.93

1kg of apples cost £1.95

Work out the cost of 1kg of mushrooms.

£ ..... [3]

18. Which of these numbers is 6 less than −1.4?

Circle your answer.

[1]

-8.4 -7.4 -2.0 4.6

19. Tom earns £9.20 per hour.

He works for

24 hours each week

48 weeks each year.

He pays tax if he earns more than £10 000 per year.

Does Tom pay tax?

You must show your working.

[2]

20. Luke saves 10p coins and 20p coins.

He has

three times as many 10p coins as 20p coins

a total of £17

How many 10p coins does he have?

[3]

21. Colin drinks of a litre of milk each day.

Milk costs 89p for a 2-litre carton and 49p for a 1-litre carton.

What is the smallest amount that Colin would have to spend to buy milk for one week?

Show your working.

£ ..... [3]

22. Henry is thinking of having a water meter.

These are the two ways he can pay for the water he uses.

**Water Meter**

A charge of £28.20 per year

**plus**

91.22p for every cubic metre of water used

1 cubic metre = 1000 litres

**No Water Meter**

A charge of £107 per year

Henry uses an average of 180 litres of water each day.

Use this information to determine whether or not Henry should have a water meter.

[5]

23. Work out 23.7 - 2.5 x 8

[2]

24. Write these numbers in order starting with the smallest.

2.303 2.3 2.33 2.03

[1]

25. Jon has 78p

Nat has £3.52

Nat gives Jon some money so that they both have the same amount.

How much does Nat give Jon?

[2]

26. In March, Kim pays the same amount for each song she downloads.

She pays £35.60 for 40 songs.

In April, she pays 5p more for each song.

She has a £30 voucher.

What is the maximum number of songs she can download using the voucher?

[3]

27. In 2012 electricity cost 15p per unit.

A family used 3729 units

In 2013 electricity cost 17p per unit.

The family used 3506 units.

How much more did the family pay for electricity in 2013?

[3]

28. Amir buys 10 bags of daffodil bulbs at a total cost of £24.

A label on each bag states that it contains between 30 and 40 bulbs.

Amir states that the cost per single daffodil is 8p.

(a) Explain how Amir reached this conclusion.

You must show working to support your answer.

[2]

(b) What could have been the lowest cost per single daffodil bulb that Amir paid?

[2]

(c) Using your answers to parts (a) and (b), write down what conclusion can be made about the cost of a single daffodil bulb.

[1]

29. (a) Lisa buys the following items from an online music store.

Complete her bill.

| Item | Cost |
|---|---|
| 10 badges at 85p each | £ |
| 3 T-shirts at £7.95 each | £ |
| 20 blank CDs at £2.49 per pack of 5 | £ |
| **Total** | £ |

[3]

(b) The online store gives free delivery when the total cost is £50 or over.

How much more does Lisa need to spend to get free delivery?

[1]

(c) The music store also has a special offer on music-video downloads.

| |
|---|
| Download one music-video for £1.99 |
| SPECIAL OFFER TODAY |
| 3 for the price of 2 |

What is the cost of 9 music-video downloads with this special offer?

[2]

30. The total cost of 6 copies of a magazine and 4 copies of a newspaper is £29.04.

The magazines cost £4.12 each.

Find the cost of one newspaper.

[3]

31. Write the following numbers in order of size, smallest first.

60.6 6.601 6.106 0.6 6.06

..... ..... ..... ..... ..... [2]

32. Write down the value of the 3 in 16.35

[1]

33. A shop sells pens at different prices.
The cheapest pens in the shop cost 27p each.

Lottie buys 18 pens from the shop.
She pays with a £10 note.

(a) If Lottie buys 18 of the cheapest pens, how much change should Lottie get?

£..... [2]

Instead of buying the cheapest pens, Lottie buys 18 of the more expensive pens.

She still pays with a £10 note.

(b) How does this affect the amount of change she should get?

[1]

34. Boxes of chocolates cost £3.69 each.

A shop has an offer.

Boxes of chocolates

3 for the price of 2

Ali has £50

He is going to get as many boxes of chocolates as possible.

How many boxes of chocolates can Ali get?

[3]

35. Work out 25.8 + 12.6 ÷ 2

[2]

36. Sam spends exactly £20 on petrol.

The petrol costs £1.45 per litre.

Work out the number of litres of petrol she buys.

Give your answer to 1 decimal place.

[3]

37. Here is a bank statement.

| Date | Description | Credit £ | Debit £ | Balance £ |
|---|---|---|---|---|
| 13 Oct | Starting balance | | | 136.05 |
| 14 Oct | Cash paid in | 40.00 | | 176.05 |
| 15 Oct | Refund | 65.20 | | _____ |
| 16 Oct | Go Shop | | 83.19 | _____ |
| 17 Oct | Water bill | | 164.76 | _____ |
| 18 Oct | Wage | 46.00 | | _____ |

Complete the balance column.

[3]

# CREDITS AND NOTES

| Q | Awarding Body | Q | Awarding Body | Q | Awarding Body | Q | Awarding Body |
|---|---|---|---|---|---|---|---|
| 1 | OCR | 13 | Pearson Edexcel | 25 | AQA | 37 | AQA |
| 2 | OCR | 14 | Pearson Edexcel | 26 | AQA | | |
| 3 | OCR | 15 | Pearson Edexcel | 27 | AQA | | |
| 4 | OCR | 16 | Pearson Edexcel | 28 | WJEC Eduqas | | |
| 5 | OCR | 17 | Pearson Edexcel | 29 | WJEC Eduqas | | |
| 6 | OCR | 18 | AQA | 30 | WJEC Eduqas | | |
| 7 | AQA | 19 | AQA | 31 | OCR | | |
| 8 | AQA | 20 | AQA | 32 | Pearson Edexcel | | |
| 9 | AQA | 21 | OCR | 33 | Pearson Edexcel | | |
| 10 | AQA | 22 | Pearson Edexcel | 34 | Pearson Edexcel | | |
| 11 | AQA | 23 | AQA | 35 | AQA | | |
| 12 | Pearson Edexcel | 24 | AQA | 36 | AQA | | |

**Notes:**

These questions have been retyped from the original sample/specimen assessment materials and whilst every effort has been made to ensure there are no errors, any that do appear are mine and not the exam board s (similarly any errors I have corrected from the originals are also my corrections and not theirs!).

Please also note that the layout in terms of fonts, answer lines and space given to each question does not reflect the actual papers to save space.

These questions have been collated by me as the basis for a GCSE working party set up by the GLOW maths hub - if you want to get involved please get in touch. The objective is to provide support to fellow teachers and to give you a flavour of how different topics "could" be examined. They should not be used to form a decision as to which board to use. There is no guarantee that a topic will or won't appear in the "live" papers from a specific exam board or that examination of a topic will be as shown in these questions.

**Links:**

AQA http://www.aqa.org.uk/subjects/mathematics/gcse/mathematics-8300

OCR http://ocr.org.uk/gcsemaths

Pearson Edexcel http://qualifications.pearson.com/en/qualifications/edexcel-gcses/mathematics-2015.html

WJEC Eduqas http://www.eduqas.co.uk/qualifications/mathematics/gcse/

**Contents:**

This version contains questions from:

AQA – Sample Assessment Material, Practice set 1 and Practice set 2

OCR – Sample Assessment Material and Practice set 1

Pearson Edexcel – Sample Assessment Material, Specimen set 1 and Specimen set 2

WJEC Eduqas – Sample Assessment Material